THE VILLAGE
INTERNATIONAL SCHOOL
"We Nurture Dreams"

| GRADE: I<br>Date: …….. | REVIEW (2023-24)<br>MATHS | Marks:10<br>Time: 30 minutes |
|---|---|---|

**Name: ……**

**Class & Section: ……..**

| Q.No. | Questions | Mark |
|---|---|---|
| 1 | Count and write the number<br> 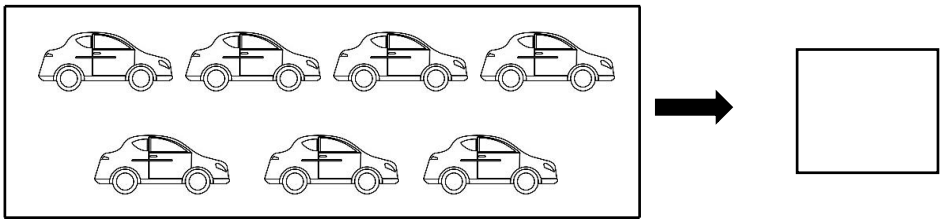 | |
| 2 | Write the missing numbers.<br>5 ☐ 7 ☐ 9 | |
| 3 | Write the number names.<br>8 → _____<br>0 → _____ | |

| | | |
|---|---|---|
| **4** | Match the following.<br><br>**2** **Six**<br><br>**9** **Two**<br><br>**6** **Nine** | |
| **5** | Count and circle the correct number.<br><br> 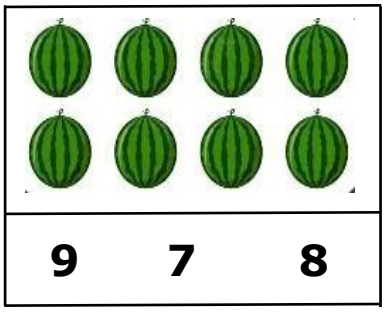 <br>**9 7 8**<br><br> 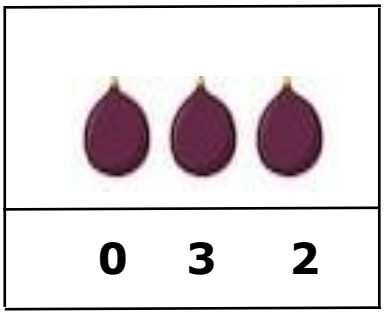 <br>**0 3 2** | |